Hide-a-Saurus Addition to 10

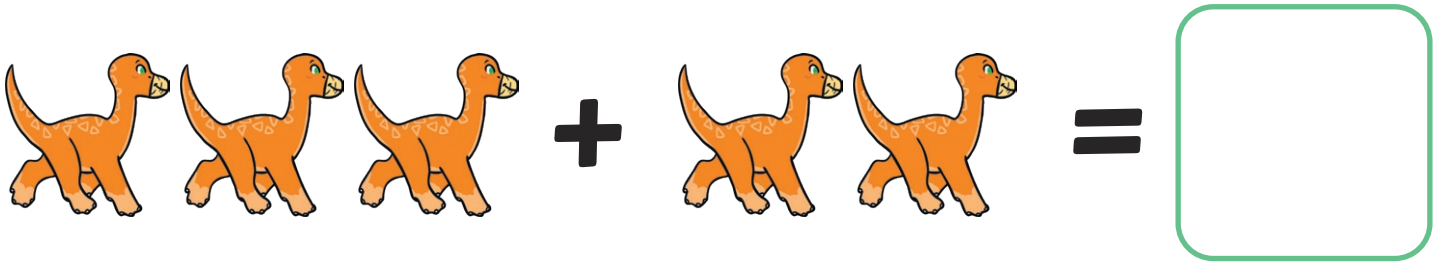

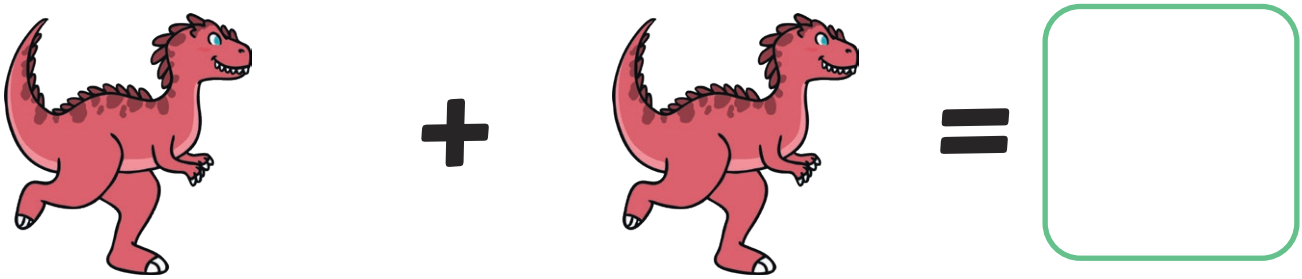

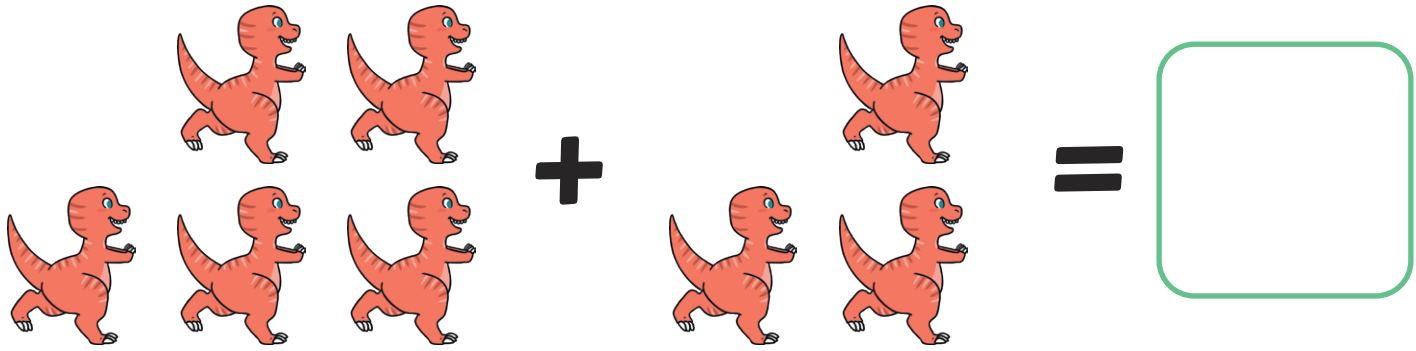

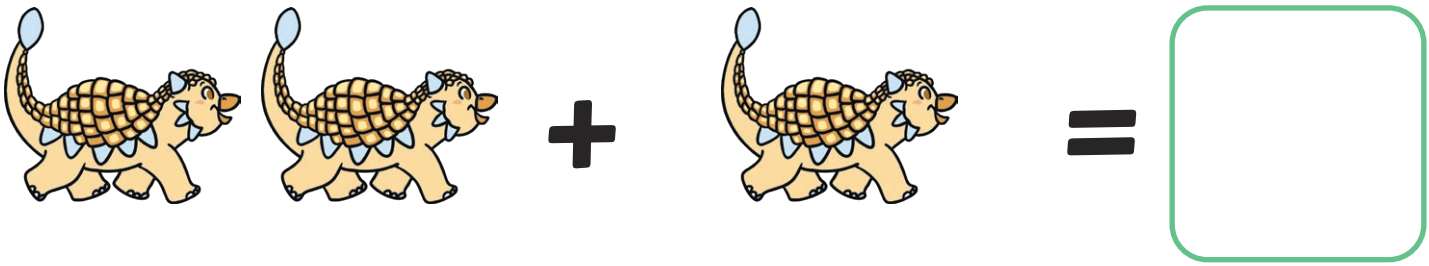

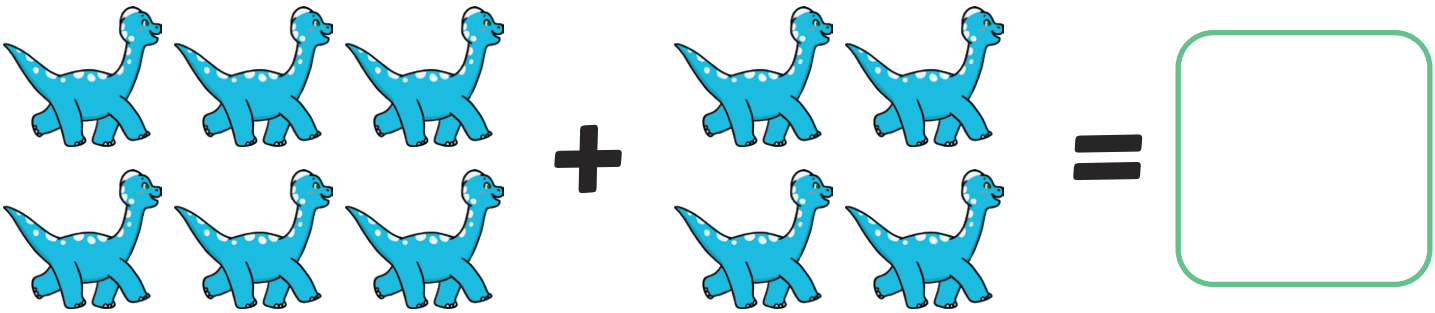

Add the number of dinosaurs and write your answers in the boxes.

Hide-a-Saurus Addition to 10

Solve the calculations and write your answers in the boxes.

1 + 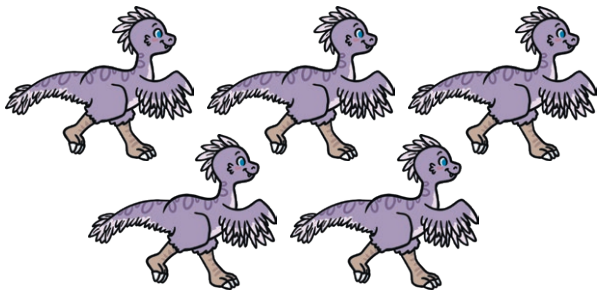 = ☐

4 + 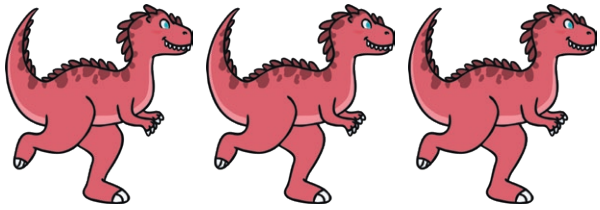 = ☐

5 + 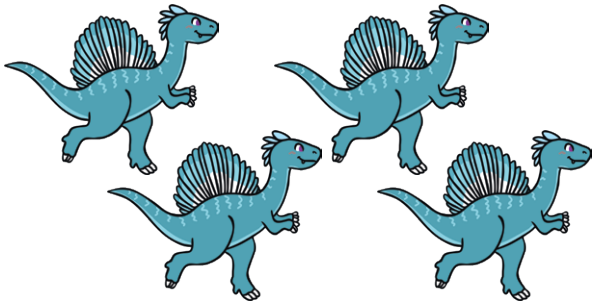 = ☐

3 + 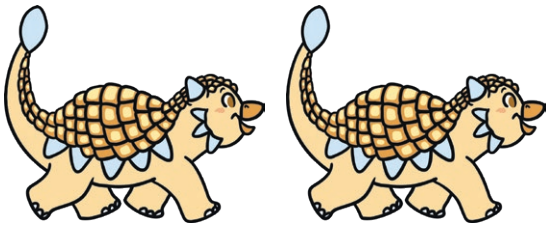 = ☐

7 + 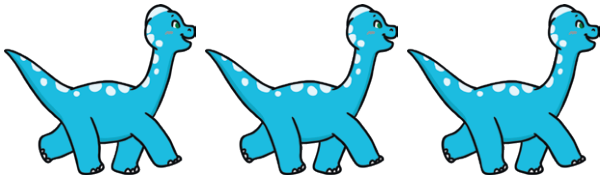 = ☐