Name _____ Date _____

Hundreds, Tens, and Ones

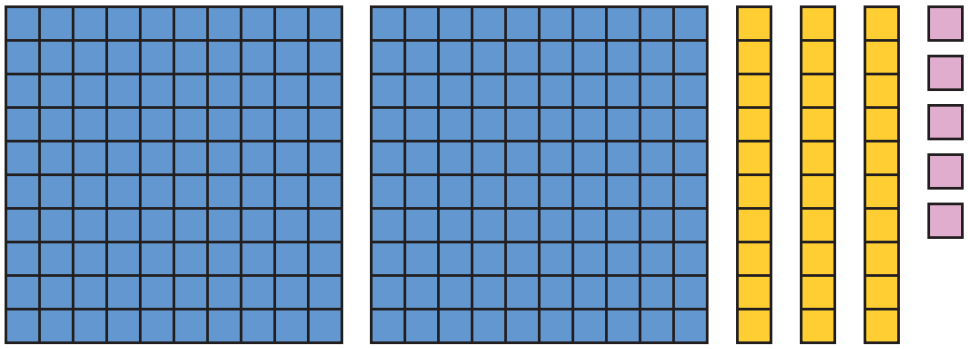

Place value is the value of a digit based on its position in a number.

__2__ **hundreds** __3__ **tens** __5__ **ones** = __235__

Directions: Count the hundreds, tens, and ones in the images below. Write the numbers in the boxes.

1.

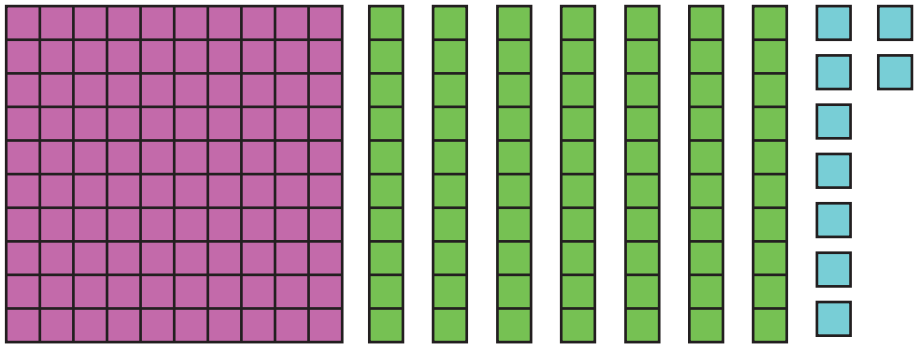

_____ **hundreds** _____ **tens** _____ **ones** = _____

2.

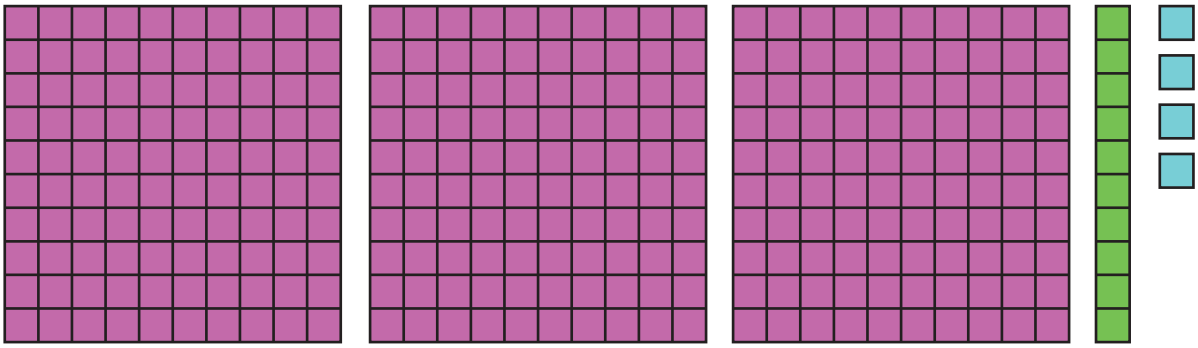

_____ **hundreds** _____ **tens** _____ **ones** = _____

© 2007 - 2021 Education.com

Name _____ Date _____

Hundreds, Tens, and Ones

3.

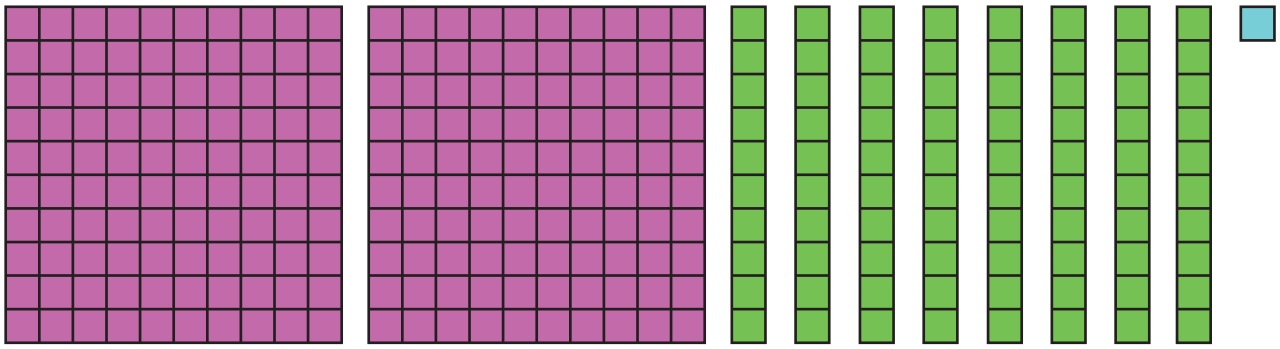

_____ **hundreds** _____ **tens** _____ **ones** = _____

4.

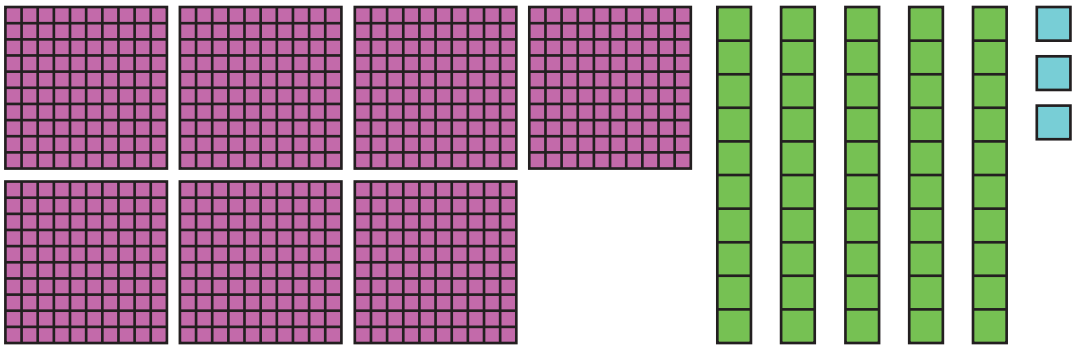

_____ **hundreds** _____ **tens** _____ **ones** = _____

5.

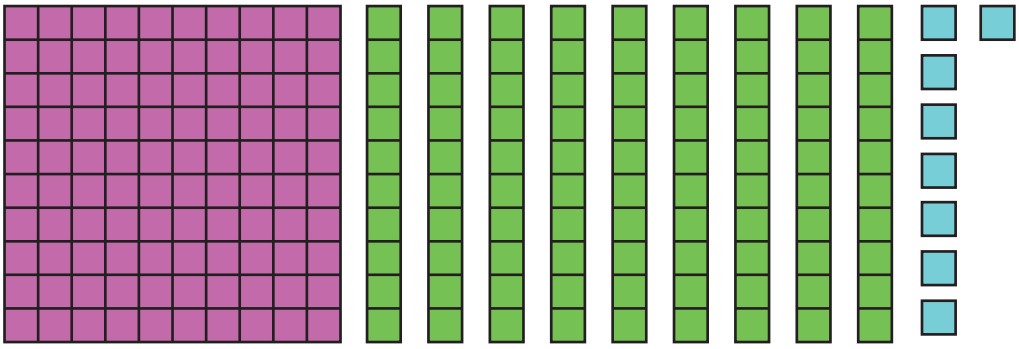

_____ **hundreds** _____ **tens** _____ **ones** = _____

© 2007 - 2021 Education.com