Number Recognition and Place Value Up to 20

twinkl

twinkl Quality Standard Approved

Can you say this number?

16

twinkl.com

Can you say this number?

13

twinkl.com

Can you say this number?

9

twinkl.com

Can you say this number?

19

twinkl.com

Can you say this number?

4

twinkl.com

Can you say this number?

20

twinkl.com

What number comes next?

0 2 4 6 8

hide answers

twinkl.com

What number comes next?

8 10 12 14 16

hide answers

twinkl.com

Blast off!

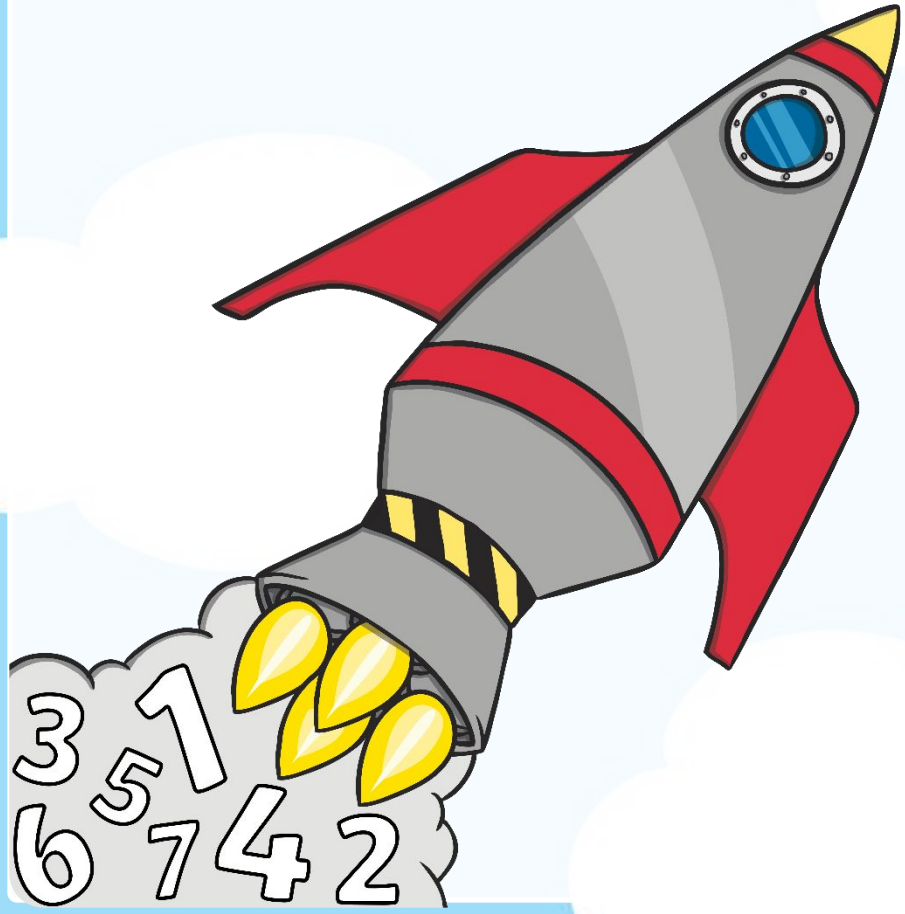

Count down to
0 from 20.

twinkl.com

How Many?

There are five sheep in each pen. How many sheep are there altogether?

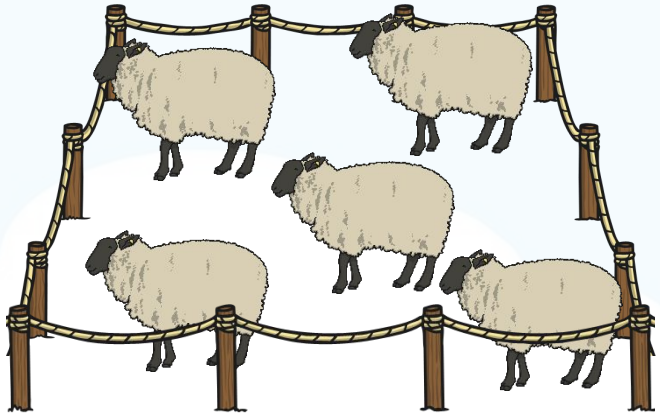

15

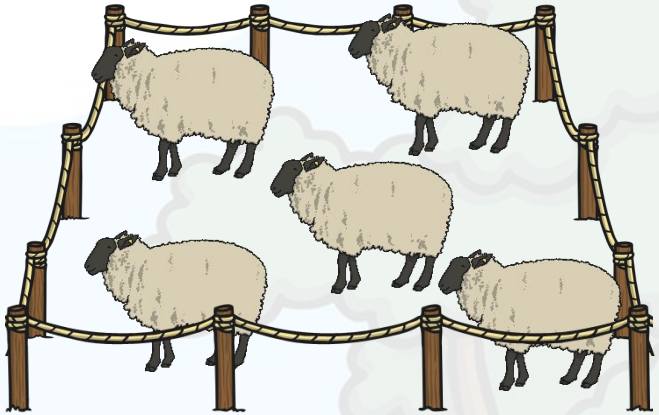

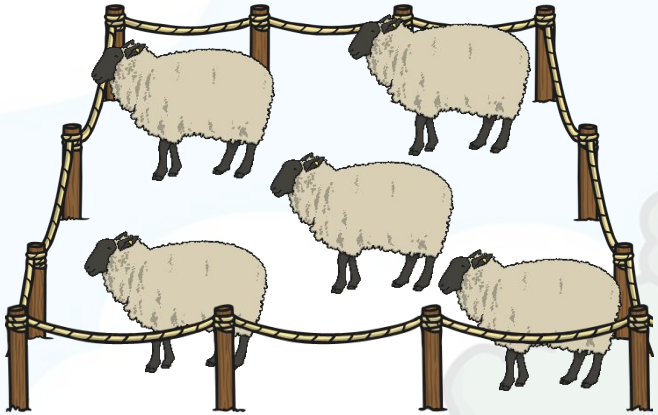

hide answers

twinkl.com

How Many?

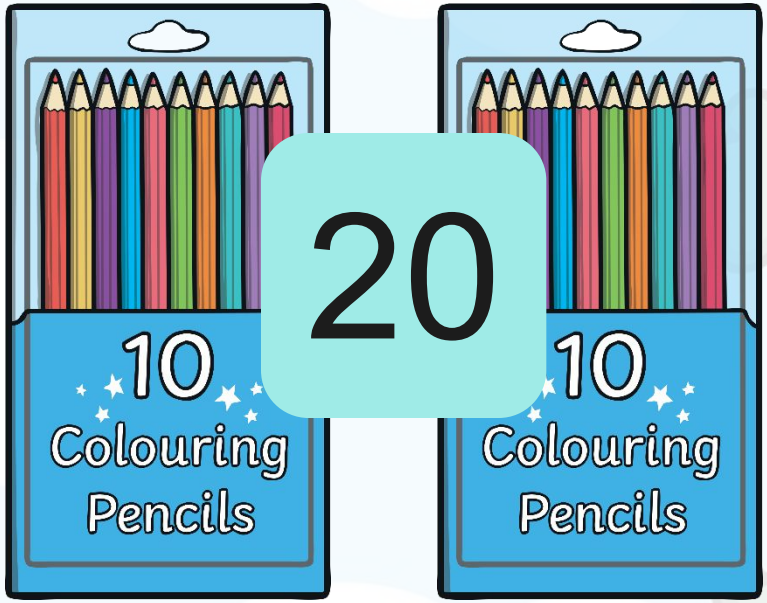

There are ten pencils in each pack. How many pencils are there altogether?

20

hide answers

twinkl.com

What Number?

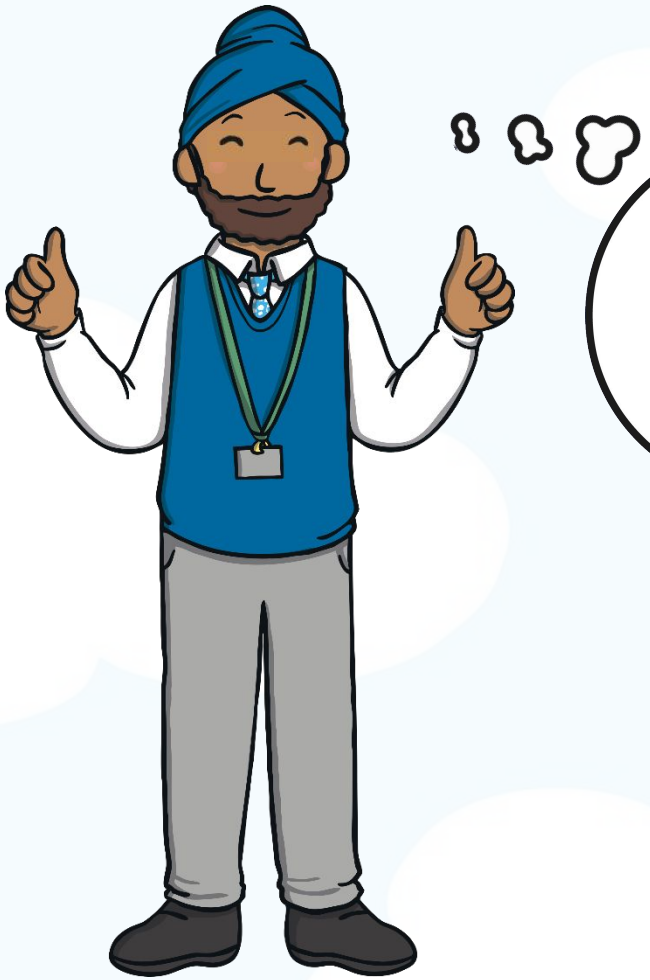

I'm thinking of a number. One more than my number is 16. What is my number?

15

hide answers

twinkl.com

What Number?

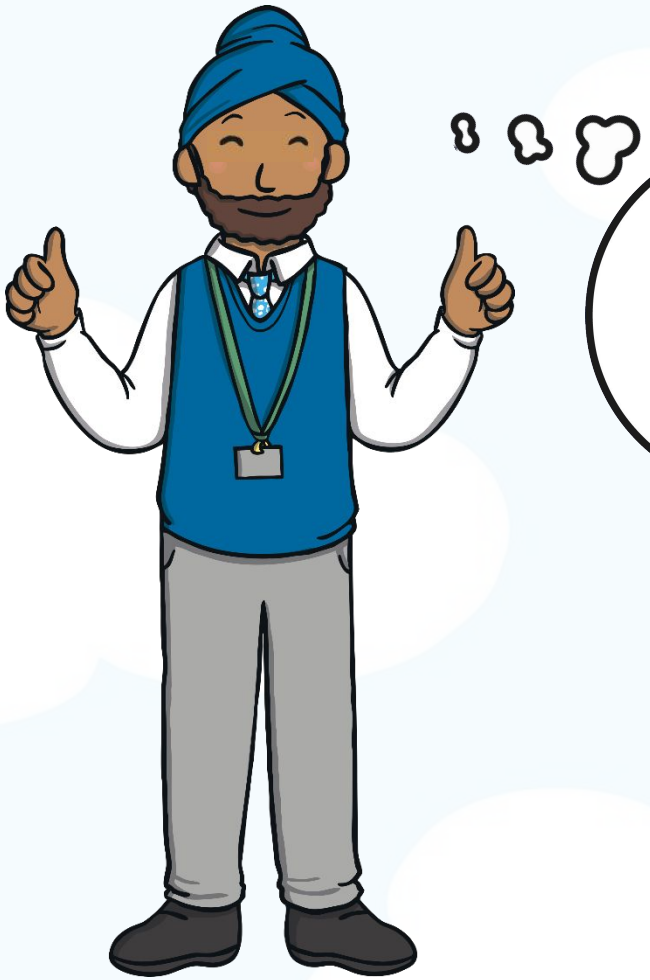

I'm thinking of a number. One less than my number is 12. What is my number?

13

hide answers

twinkl.com

How Do You Know?

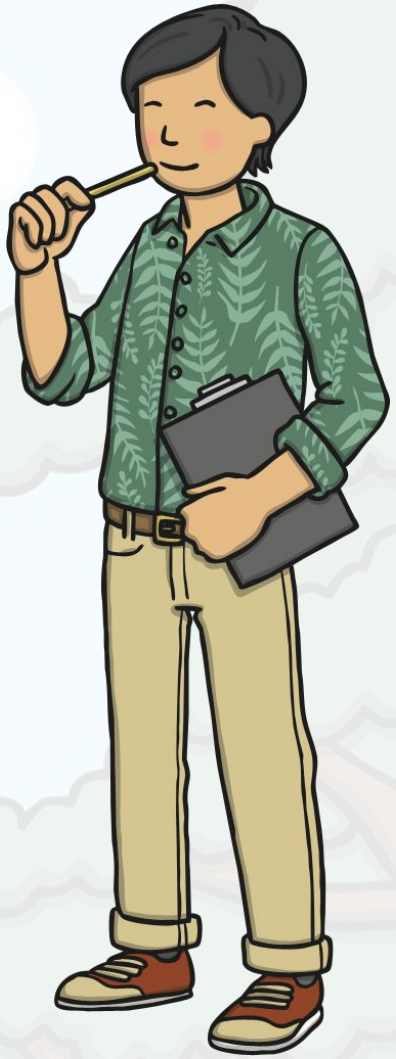

I’m going to count on from 10,
will I say the number 9?

How do you know?

twinkl.com

How Do You Know?

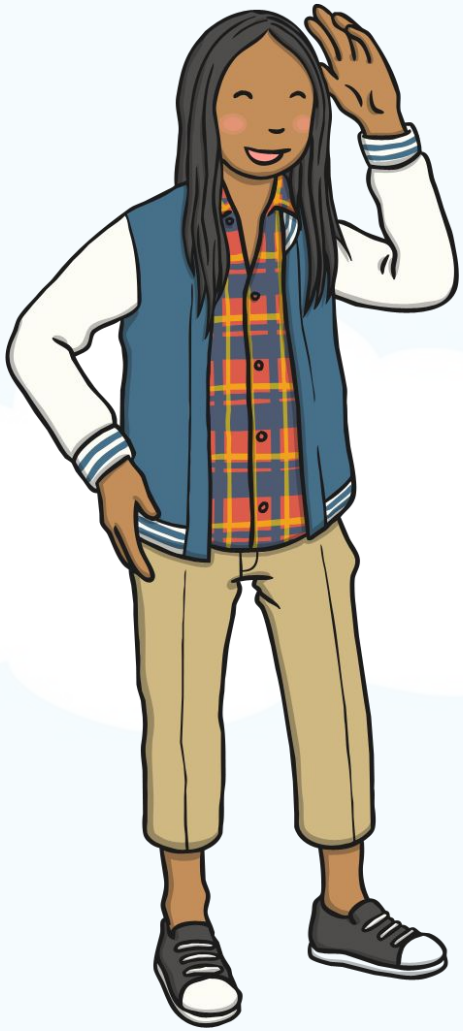

I’m going to count on in twos from 1. Will I say an even number?

How do you know?

twinkl.com

Place Value

1 3 5 8

Use two of the digit cards to make a number less than 20.

13 15 18

hide answers

twinkl.com

Place Value

1 3 5 8

Use two of the digit cards to make a number between than 10 and 20.

13 15 18

hide answers

twinkl.com

Which Numbers?

Which numbers are missing in this sequence?

12 13 14 15 16

hide answers

twinkl.com

Which Numbers?

Which numbers are missing in this sequence?

7 8 9 10 11

hide answers

twinkl.com

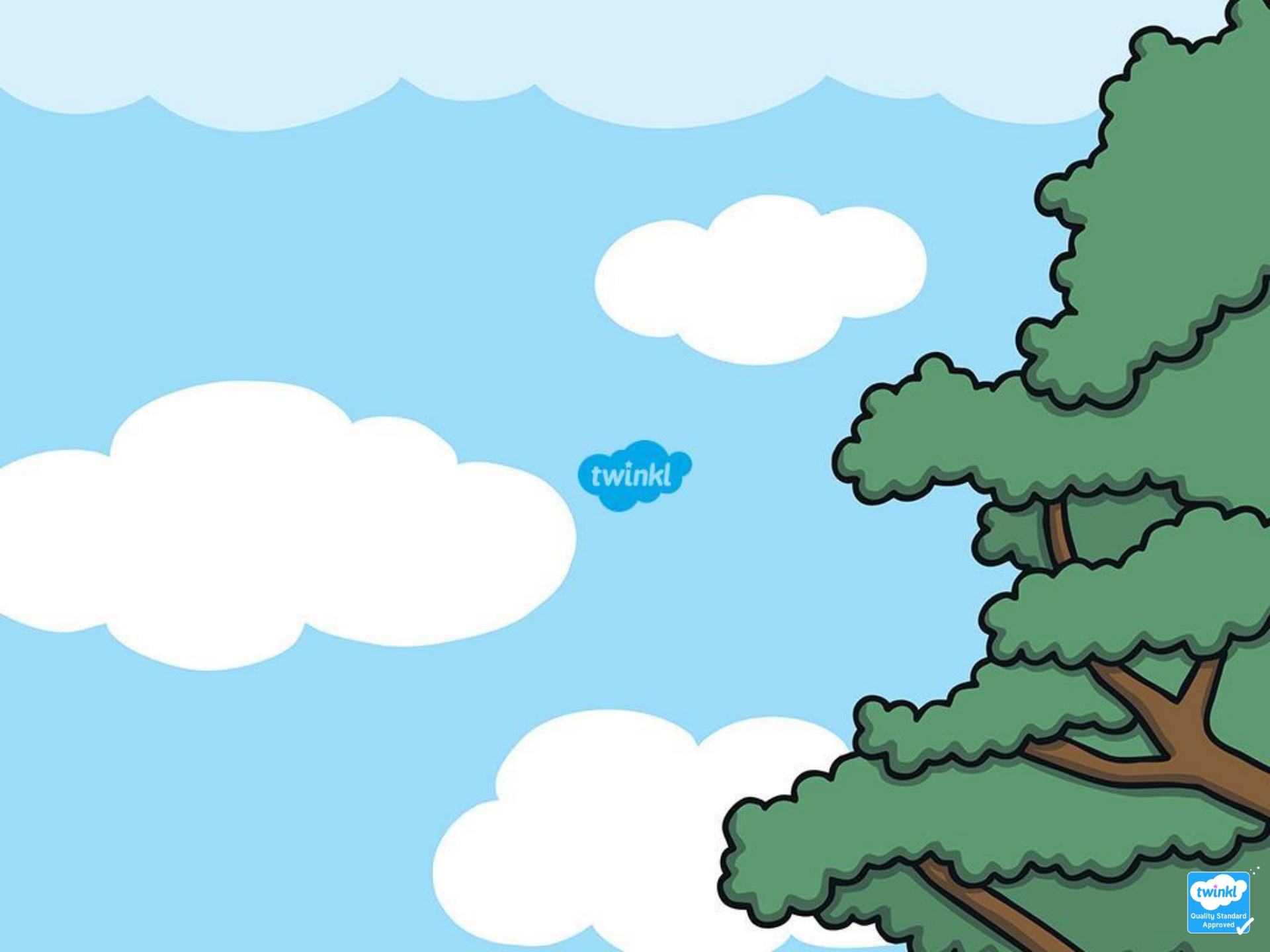
twinkl
twinkl
Quality Standard
Approved