Addition and Subtraction

Warm-Up

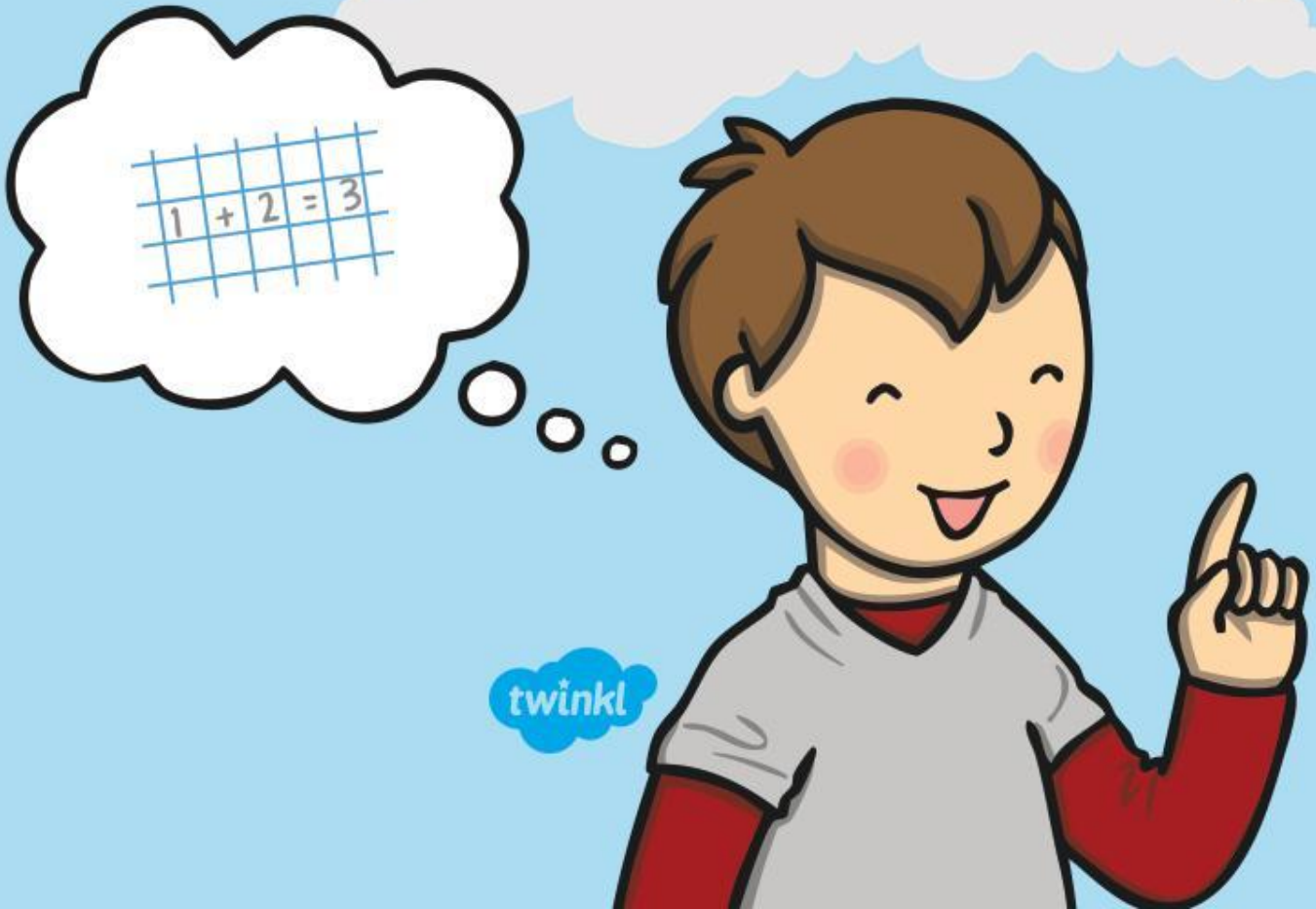

twinkl
Quality Standard Approved

Can you write this as a number sentence?

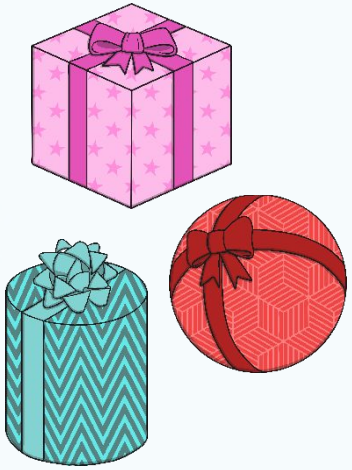

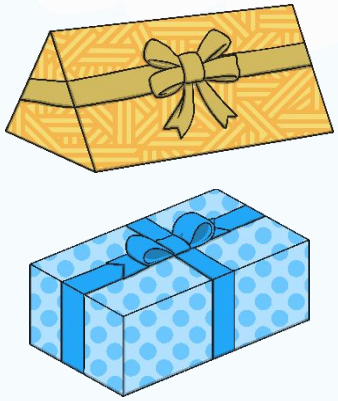

Remember to use + and =

3 + 2 = 5

answer

click to start animation

twinkl.com

Can you write this as a number sentence?

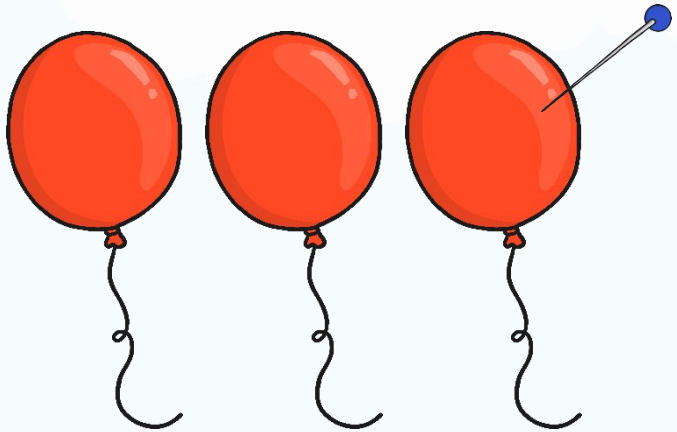

Remember to use - and =

3 - 1 =

2

answer

click to start animation

twinkl.com

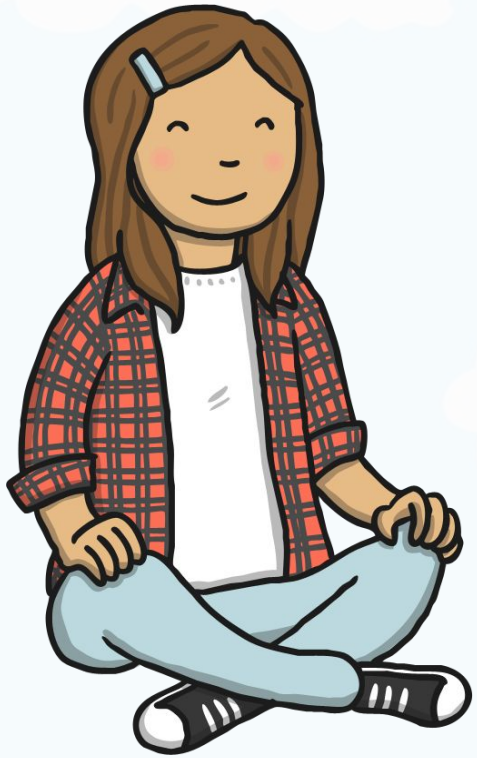

I’m thinking of a number. I’ve added 2 and my answer is 4. What was my number?

2

answer

twinkl.com

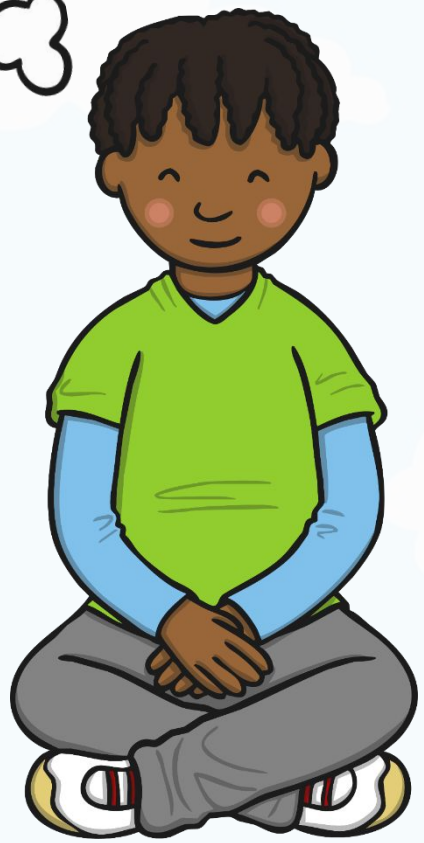

I'm thinking of a number. I've subtracted 3 and my answer is 6. What was my number?

9

answer

twinkl.com

Welcome to the Toyshop!

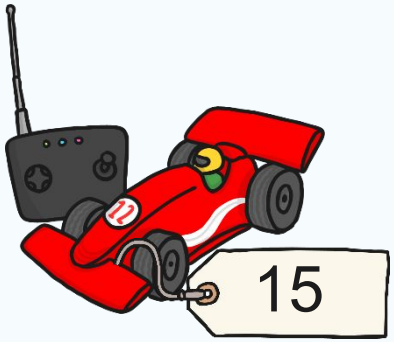

p

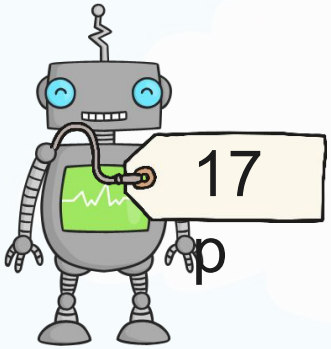

p

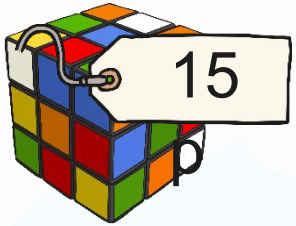

p

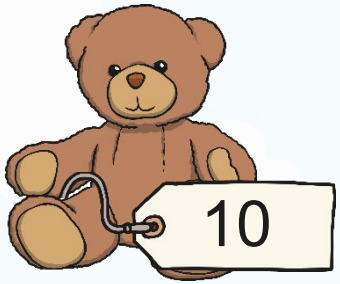

p

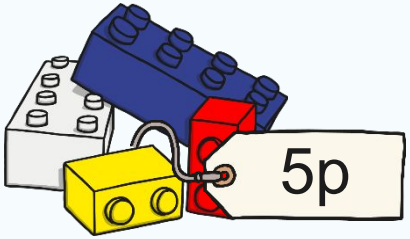

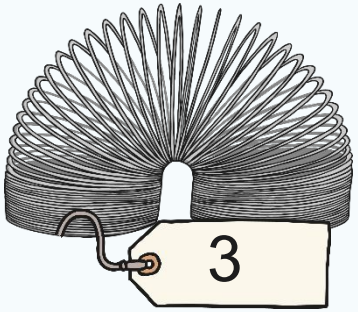

p

I have 20p to spend. Which toys can I buy?

twinkl.com

Welcome to the Toyshop!

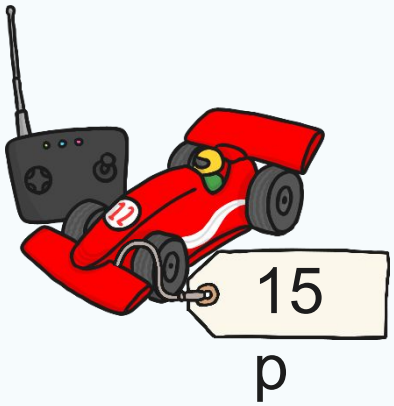

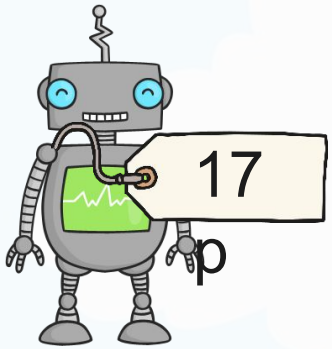

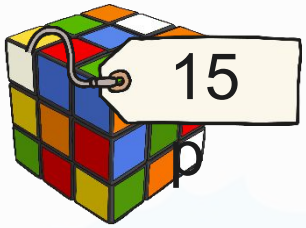

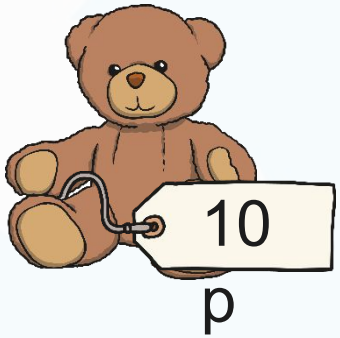

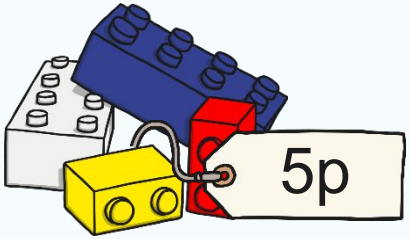

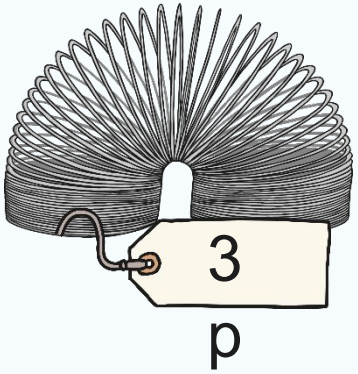

I had 10p to spend. I have bought some building bricks.
How much change should I get?

answer

5p

twinkl.com

Making a Total

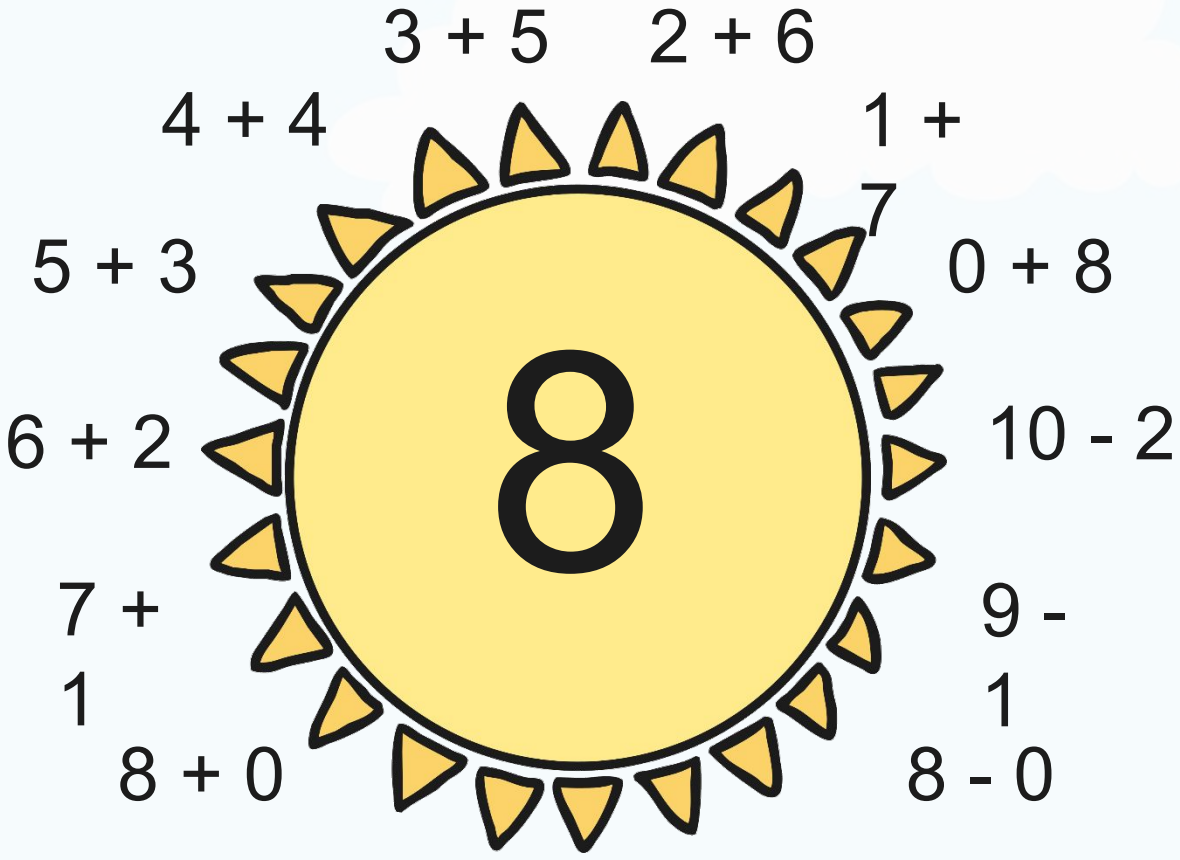

How many ways do you know to make a total of 8?

answers

twinkl.com

Making a Total

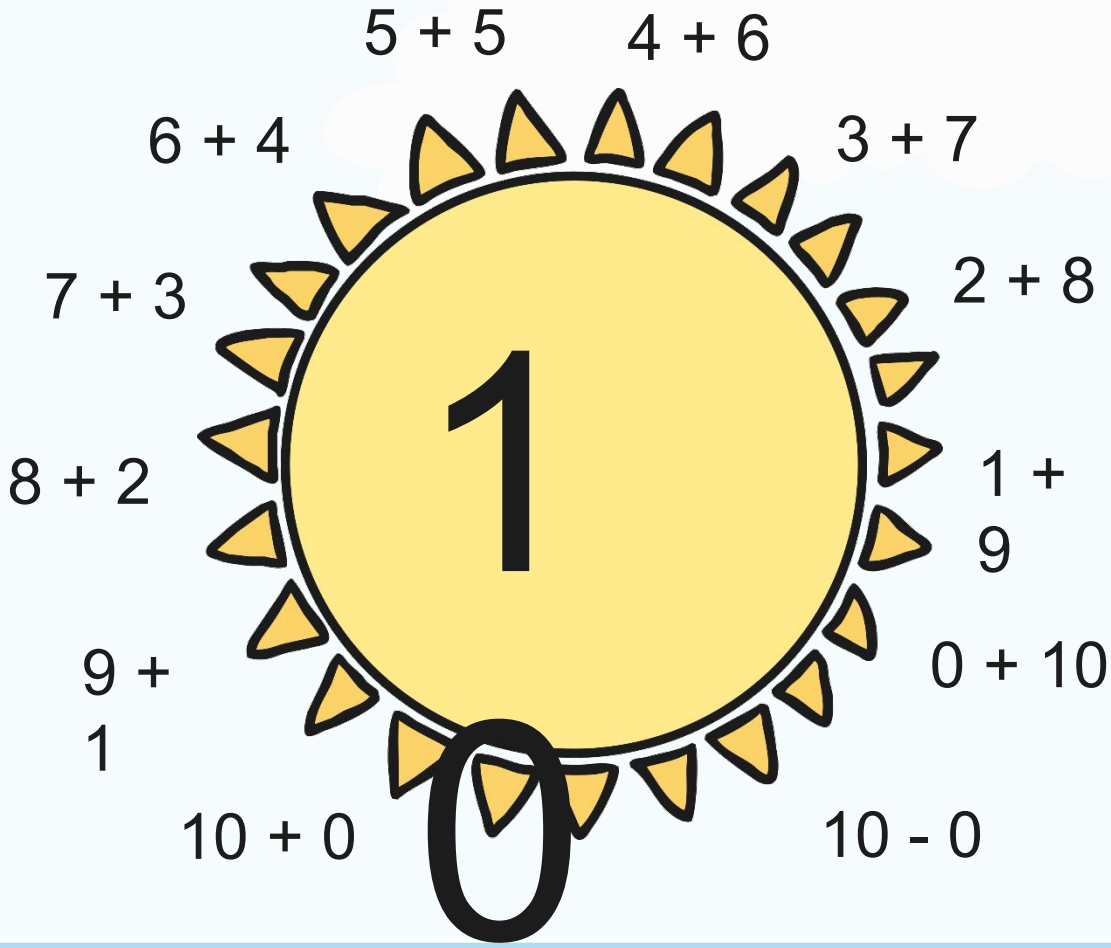

How many ways do you know to make a total of 10?

answers

twinkl.com

Fill in the missing numbers.

0	+	1	=	1
1	+	0	=	1
2	+	8	=	0
3	+	7	=	1
4	+		=	0
5	+	6	=	1
		5		0
				1
				0

answers

twinkl.com

Fill in the missing number.

$$1 + 1 + \boxed{1} = 3$$

answers

twinkl.com

Fill in the missing number.

$$4 + 1 + \boxed{5} = 10$$

answers

twinkl.com

Fill in the missing number.

10 - 0 = 10

answers

twinkl.com

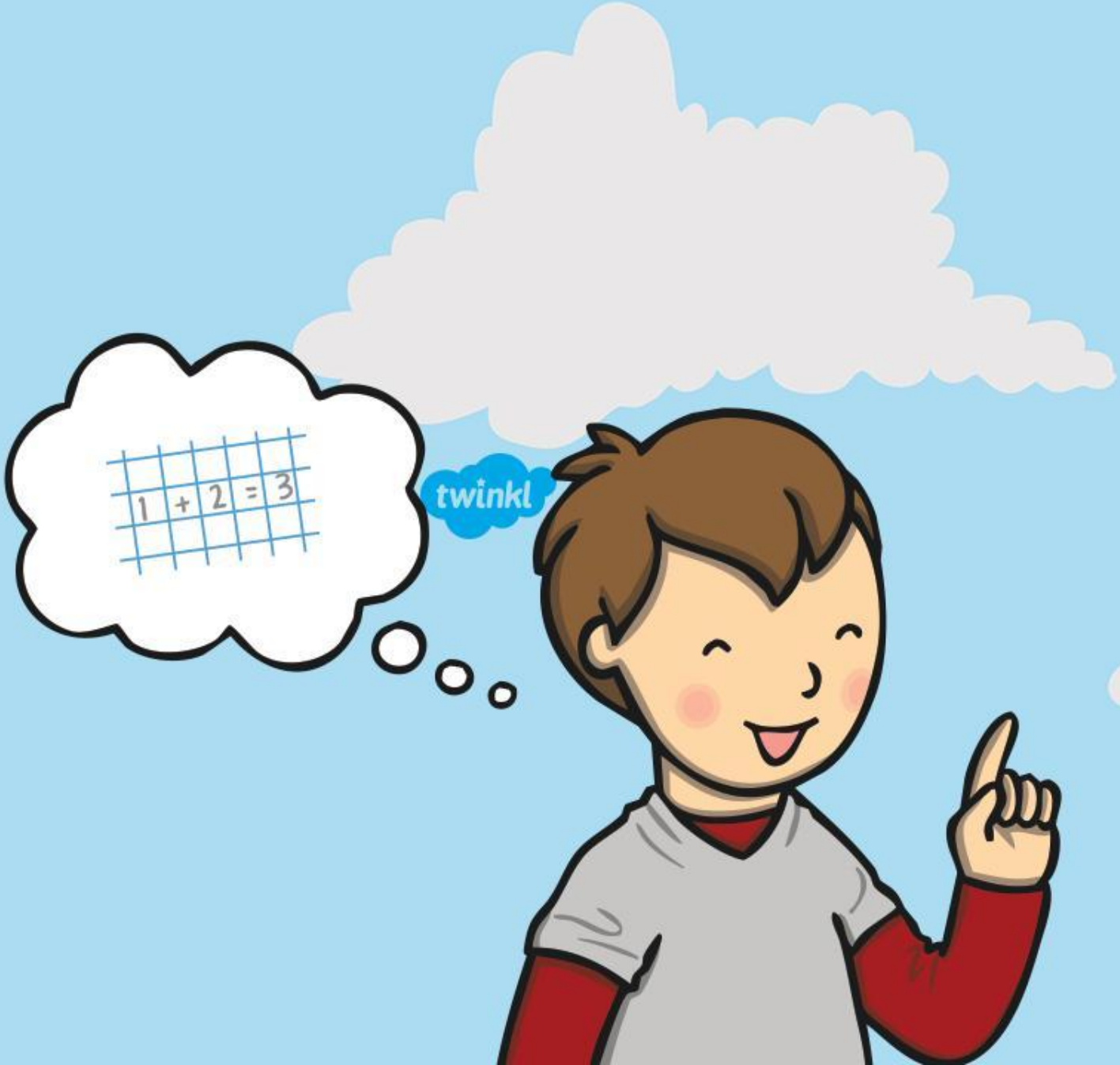

twinkl
Quality Standard
Approved